Cambridge IGCSE

Cambridge International Examinations
Cambridge International General Certificate of Secondary Education

CANDIDATE NAME	

CENTRE NUMBER						CANDIDATE NUMBER				

3291754855

MATHEMATICS **0580/21**

Paper 2 (Extended) **May/June 2015**

1 hour 30 minutes

Candidates answer on the Question Paper.

Additional Materials: Electronic calculator Geometrical instruments
Tracing paper (optional)

READ THESE INSTRUCTIONS FIRST

Write your Centre number, candidate number and name on all the work you hand in.
Write in dark blue or black pen.
You may use an HB pencil for any diagrams or graphs.
Do not use staples, paper clips, glue or correction fluid.
DO **NOT** WRITE IN ANY BARCODES.

Answer **all** questions.
If working is needed for any question it must be shown below that question.
Electronic calculators should be used.
If the degree of accuracy is not specified in the question, and if the answer is not exact, give the answer to three significant figures. Give answers in degrees to one decimal place.
For π, use either your calculator value or 3.142.

At the end of the examination, fasten all your work securely together.
The number of marks is given in brackets [ ] at the end of each question or part question.
The total of the marks for this paper is 70.

The syllabus is approved for use in England, Wales and Northern Ireland as a Cambridge International Level 1/Level 2 Certificate.

This document consists of **12** printed pages.

DC (AC/FD) 101622/2
© UCLES 2015

CAMBRIDGE International Examinations

1 At noon the temperature was 4 °C.
At midnight the temperature was –5.5 °C.

Work out the difference in temperature between noon and midnight.

Answer ..... °C [1]

---

2 Use your calculator to work out $\sqrt{10 + 0.6 \times (8.3^2 + 5)}$.

Answer ..... [1]

---

3 Write 270 000 in standard form.

Answer ..... [1]

---

4 Expand and simplify.

$$x(2x + 3) + 5(x - 7)$$

Answer ..... [2]

---

5 Paul and Sammy take part in a race.
The probability that Paul wins the race is $\frac{9}{35}$.
The probability that Sammy wins the race is 26%.

Who is more likely to win the race?
Give a reason for your answer.

Answer ..... because ..... [2]

---

6 Rice is sold in 75 gram packs and 120 gram packs.
The masses of both packs are given correct to the nearest gram.

Calculate the lower bound for the difference in mass between the two packs.

Answer ..... g [2]

---

7 Simplify.

$$6uw^{-3} \times 4uw^{6}$$

Answer ..... [2]

---

8 The point A has co-ordinates $(-4, 6)$ and the point B has co-ordinates $(7, -2)$.

Calculate the length of the line AB.

Answer AB = ... units [3]

---

9 **Without using a calculator**, work out $1\frac{4}{5} \div \frac{3}{7}$.

Show all your working and give your answer as a fraction in its lowest terms.

Answer ..... [3]

10

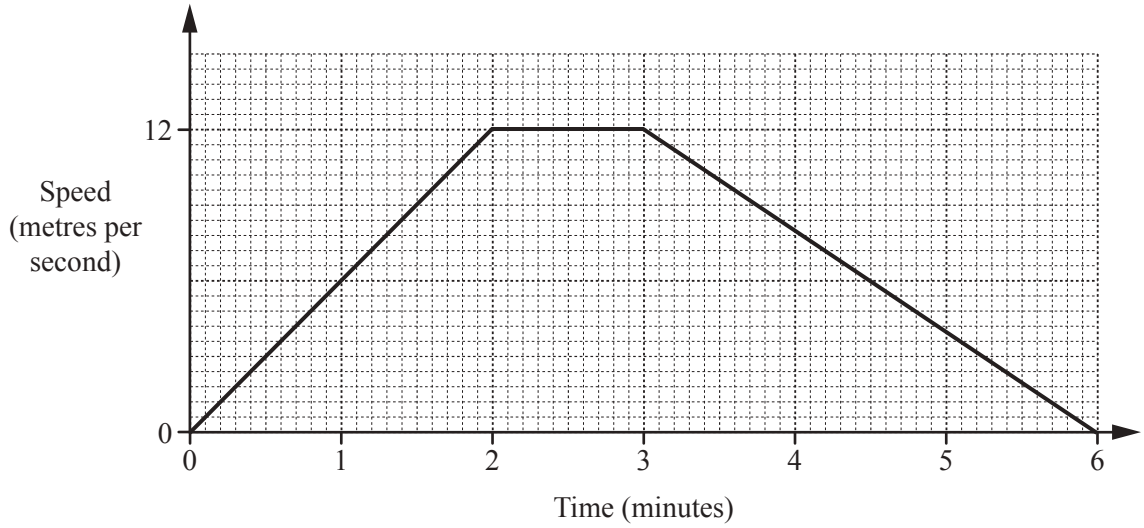

A tram leaves a station and accelerates for 2 **minutes** until it reaches a speed of 12 metres per second.
It continues at this speed for 1 minute.
It then decelerates for 3 minutes until it stops at the next station.
The diagram shows the speed-time graph for this journey.

Calculate the distance, in metres, between the two stations.

Answer ..... m [3]

---

11 Find the *n*th term of each sequence.

(a) 4, 8, 12, 16, 20, ...

Answer(a) ..... [1]

(b) 11, 20, 35, 56, 83, ...

Answer(b) ..... [2]

12 p is inversely proportional to the square of $(q + 4)$.
$p = 2$ when $q = 2$.

Find the value of p when $q = -2$.

Answer p = ... [3]

---

13 A car travels a distance of 1280 **metres** at an average speed of 64 kilometres per hour.

Calculate the time it takes for the car to travel this distance.
Give your answer in **seconds**.

Answer ..... s [3]

14

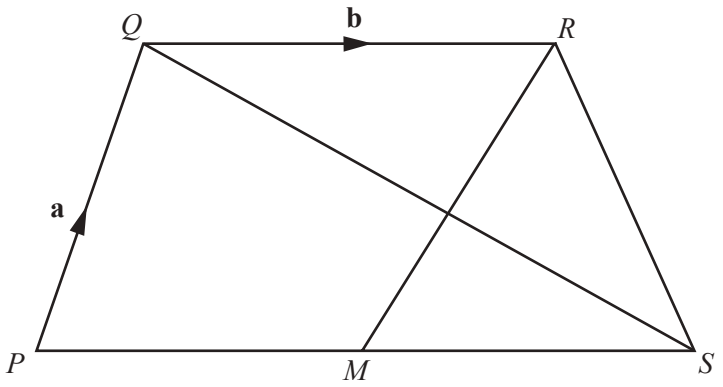

NOT TO SCALE

PQRS is a quadrilateral and *M* is the midpoint of *PS*.
$\overrightarrow{PQ} = \mathbf{a}$, $\overrightarrow{QR} = \mathbf{b}$ and $\overrightarrow{SQ} = \mathbf{a} - 2\mathbf{b}$.

(a) Show that $\overrightarrow{PS} = 2\mathbf{b}$.

Answer(a)

[1]

(b) Write down the mathematical name for the quadrilateral *PQRM*, giving reasons for your answer.

Answer(b) ..... because .....

..... [2]

15

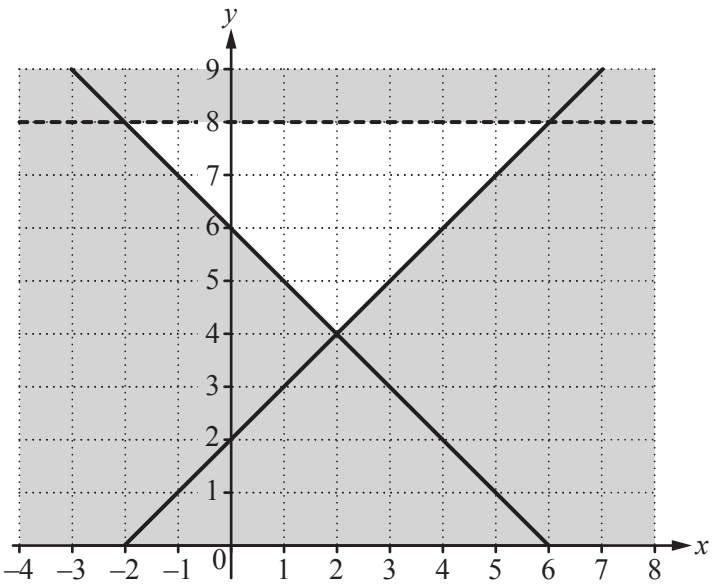

Write down the 3 inequalities which define the unshaded region.

Answer .....

.....

..... [4]

---

16 Georg invests $5000 for 14 years at a rate of 2% per year compound interest.

Calculate the interest he receives.
Give your answer correct to the nearest dollar.

Answer $ ..... [4]

---

17 **(a)** Write 30 as a product of its prime factors.

Answer(a) ..... [2]

(b) Find the lowest common multiple (LCM) of 30 and 45.

Answer(b) ..... [2]

---

18 Solve the simultaneous equations.
You must show all your working.

$$5x + 2y = -2$$
$$3x - 5y = 17.4$$

Answer x = ...

y = ... [4]

© UCLES 2015

19

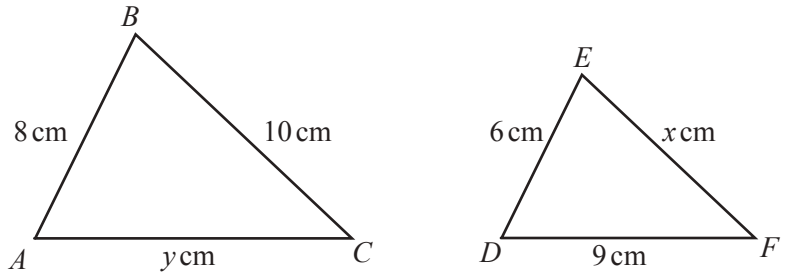

Triangle *ABC* is similar to triangle *DEF*.

Calculate the value of

(a) x,

Answer(a) x = ... [2]

(b) y.

Answer(b) y = ... [2]

---

20 Factorise completely.

(a) $yp + yt + 2xp + 2xt$

Answer(a) ..... [2]

(b) $7(h + k)^2 - 21(h + k)$

Answer(b) ..... [2]

21

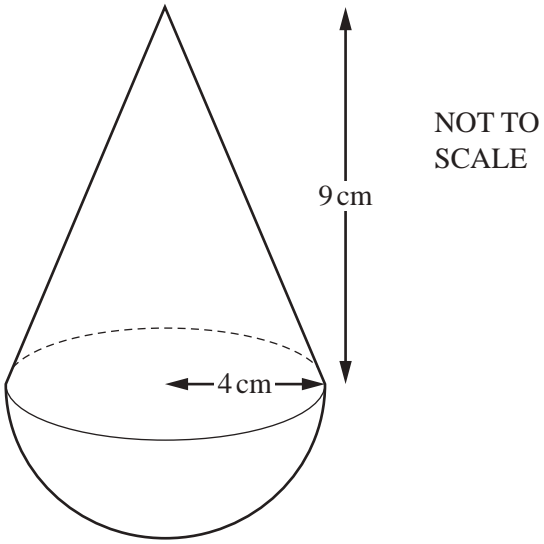

The diagram shows a toy.
The shape of the toy is a cone, with radius 4 cm and height 9 cm, on top of a hemisphere with radius 4 cm.

Calculate the volume of the toy.
Give your answer correct to the nearest cubic centimetre.

[The volume, V, of a cone with radius r and height h is $V = \frac{1}{3}\pi r^2 h$.]
[The volume, V, of a sphere with radius r is $V = \frac{4}{3}\pi r^3$.]

Answer ..... cm^3 [4]

22 **(a)** Calculate $\begin{pmatrix} 3 & 7 \\ -1 & 4 \end{pmatrix}\begin{pmatrix} -2 & 1 \\ 4 & 2 \end{pmatrix}$.

Answer(a) $\begin{pmatrix} \quad & \quad \\ \quad & \quad \end{pmatrix}$ [2]

(b) Calculate the inverse of $\begin{pmatrix} 5 & 3 \\ 6 & 4 \end{pmatrix}$.

Answer(b) $\begin{pmatrix} \quad & \quad \\ \quad & \quad \end{pmatrix}$ [2]

Question 23 is printed on the next page.

23 $f(x) = 5 - 3x$

(a) Find f(6).

Answer(a) ..... [1]

(b) Find $f(x + 2)$.

Answer(b) ..... [1]

(c) Find $ff(x)$, in its simplest form.

Answer(c) ..... [2]

(d) Find $f^{-1}(x)$, the inverse of $f(x)$.

Answer(d) $f^{-1}(x) =$ ..... [2]

Permission to reproduce items where third-party owned material protected by copyright is included has been sought and cleared where possible. Every reasonable effort has been made by the publisher (UCLES) to trace copyright holders, but if any items requiring clearance have unwittingly been included, the publisher will be pleased to make amends at the earliest possible opportunity.

To avoid the issue of disclosure of answer-related information to candidates, all copyright acknowledgements are reproduced online in the Cambridge International Examinations Copyright Acknowledgements Booklet. This is produced for each series of examinations and is freely available to download at www.cie.org.uk after the live examination series.

Cambridge International Examinations is part of the Cambridge Assessment Group. Cambridge Assessment is the brand name of University of Cambridge Local Examinations Syndicate (UCLES), which is itself a department of the University of Cambridge.

© UCLES 2015